Name Date Time

STUDY LINK 11•2

Comparing Geometric Solids

SRB 147 148

Name the figures, and label their bases, vertices, and edges.

Geometric Solids

Name	Bases	Vertices	Edges
Example 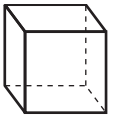 cube	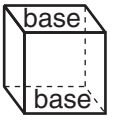	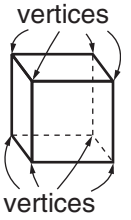	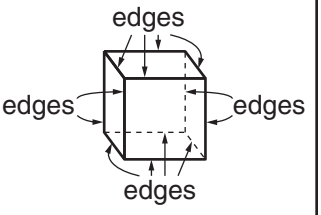
1. 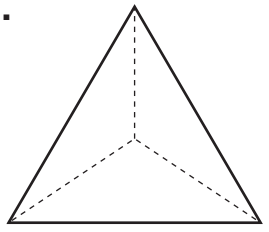 _____	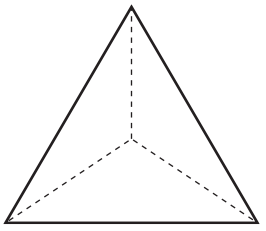	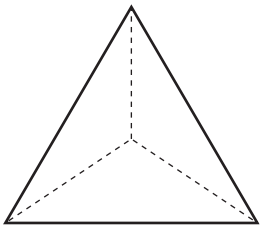	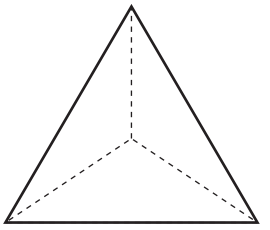
2. 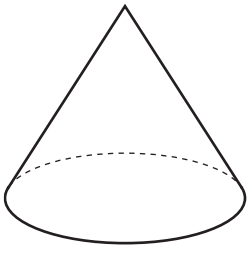 _____	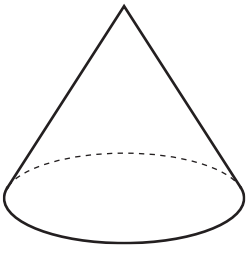	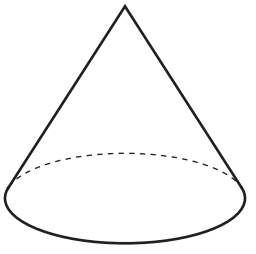	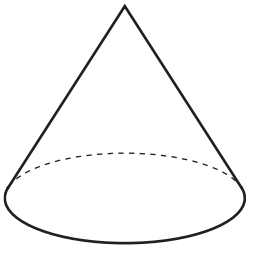
3. 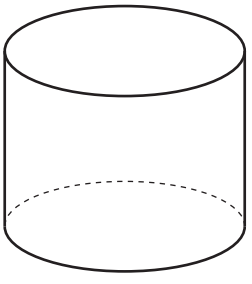 _____	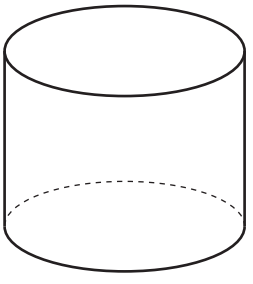	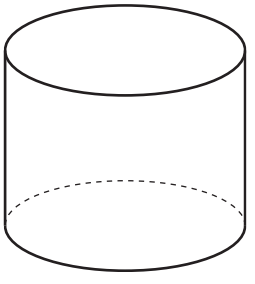	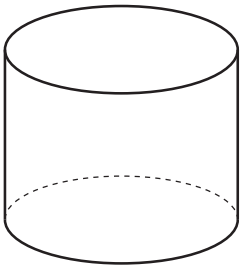

Copyright © Wright Group/McGraw-Hill